Arbeitsblatt 10

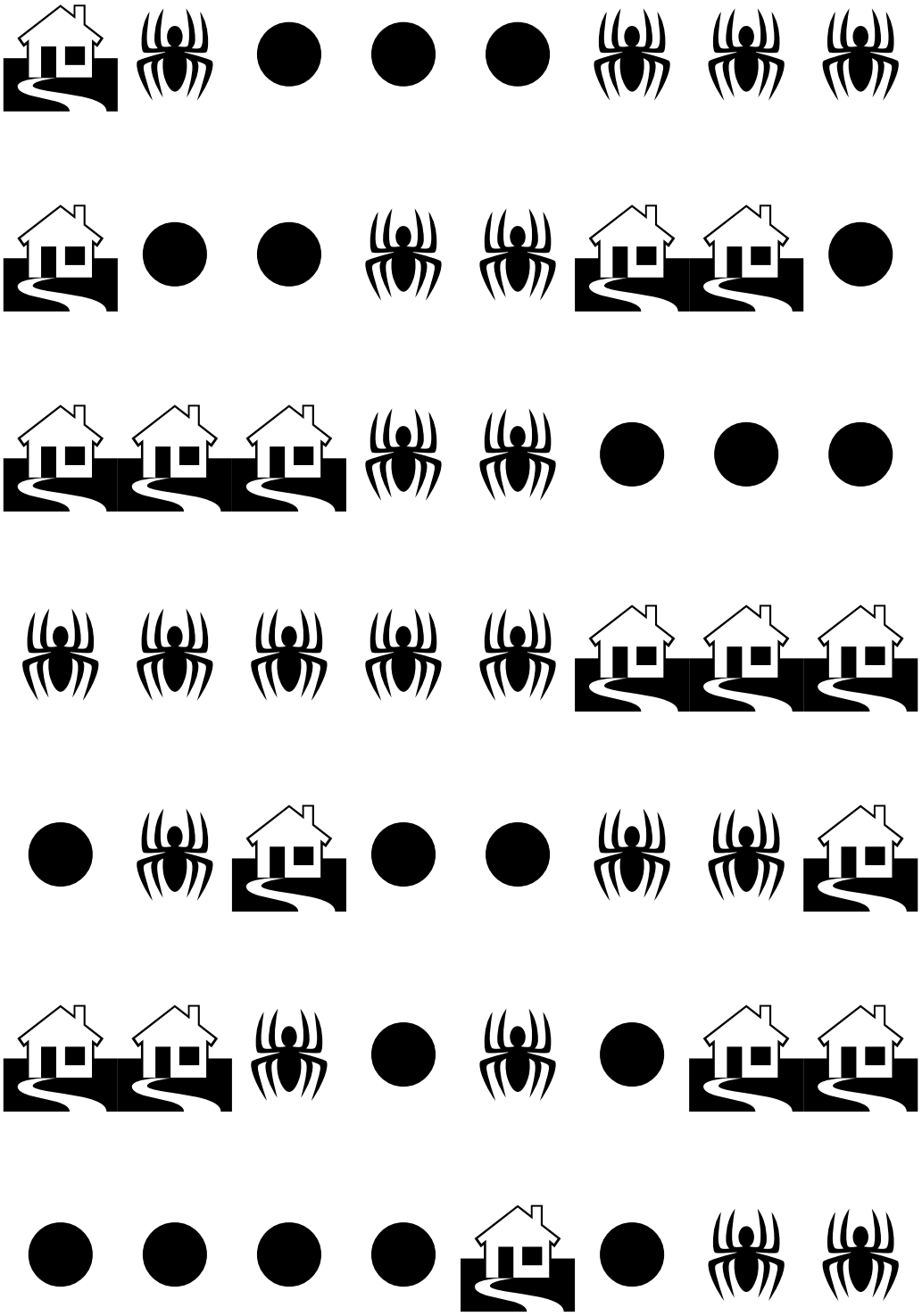

Wie viele Häuser, Spinnen und Punkte findest du!

Häuser _____ Spinnen_____ Punkte_____